Name _____

# physics, technology and engineering in automobile racing
# review/assessment questions

1. Draw a free-body diagram for a block being pushed across the floor.

2. Use all 3 of Newton's laws of motion to explain a race car accelerating out of the pit area and increasing to race speed.

3. How much distance could a race car and driver cover at 200 mph while her opponents are in the pits for 15 seconds?

4. How much force would it take to increase the speed of a 1,400 kilogram race car from 0 to 180 miles per hour (80.5 meters/second) in 8 seconds? (Use meters/second for velocity when calculating force.)

5. Calculate the time it takes to complete a 500-mile race at Daytona International Speedway if a race car covers 350 miles at 180 miles per hour and 150 miles at 200 miles per hour.

6. Explain at least 5 examples of Newton's laws of motion as they apply to an accident during an automobile race.

7. How much work and power does a race car exert if the car creates a force of 400 Newtons through 100 meters over 4 seconds?

8. Explain which single innovation in race car engineering you feel has been the most important.

# physics, technology and engineering in automobile racing
# review/assessment questions

1.

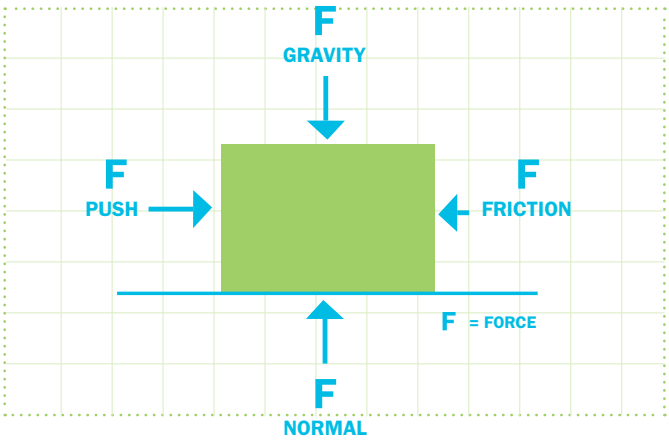

Draw a free-body diagram for a block being pushed across the floor.

2. Use all 3 of Newton's laws of motion to explain a race car accelerating out of the pit area and increasing to race speed.

***Possibilities include***

***1st law***

*A. Car begins at rest, but an outside force causes it to accelerate.*

*B. Once a race car is moving, it keeps moving.*

*C. Driver feels the seat push on his back and neck during acceleration as she tends to remain where she was.*

***2nd law***

*A. The force of the engine causes acceleration.*

*B. The lighter the car, the faster it accelerates.*

*C. Forces from friction on tires and wind force try to slow the race car.*

***3rd law***

*A. The tires push backward, and the track pushes forward.*

*B. If there is gravel or dirt on the track, the gravel or dirt will fly back as a car accelerates forward.*

*C. The car's seat pushes on the driver and the driver pushes back on the seat.*

3. How much distance could a race car and driver cover at 200 mph while her opponents are in the pits for 15 seconds?

***First convert seconds of time to hours***

*15 sec * 1 hr/3,600 sec = .00417 hr*

*D = v * t = 200 mi/ hr * .00417 hr = .83 mi*

*Her car would cover .83 miles while her opponents are in the pits.*

4. How much force would it take to increase the speed of a 1,400 kilogram race car from 0 to 180 miles per hour (80.5 meters/second) in 8 seconds? (Use meters/second for velocity when calculating force.)

***Acceleration a =***

*$\Delta v / \Delta t$ = 80.5 m/sec / 8 sec = 10.06 m/sec$^2$*

***F = ma =***

*1,400 kilogram * 10.06 m/sec$^2$ = 14,087 Newtons*

5. Calculate the time it takes to complete a 500-mile race at Daytona International Speedway if a race car covers 350 miles at 180 miles per hour and 150 miles at 200 miles per hour.

***Calculate the time for each section***

*T = d/v = 350 mi/ 180 mi/hr = 1.944 hours*

*T = d/v = 150 mi / 200 mi/hr = .75 hour*

*Total time = 1.944 hr + .75 hr = 2.69 hours*

6. Explain at least 5 examples of Newton's laws of motion as they apply to an accident during an automobile race.

***Examples include***

*A. 1st law: Once in motion, the car and driver tend to keep going.*

*B. 1st law: All the cars tend to keep going forward.*

*C. 1st law: 5-point seat belt keeps the driver from flying forward.*

*D. 1st law: If the tires hit the infield track while the car is sideways, the top of the car keeps going, and car flips.*

*E. 2nd law: The brakes on a car will decelerate the car.*

*F. 2nd law: If a car hits another car, it will push and accelerate the car in another direction.*

7. How much work and power does a race car exert if the car creates a force of 400 Newtons through 100 meters over 4 seconds?

***Work** = F * d = 400N * 100 m = 40,000 j*

***Power** = Work / time =*

*40,000 j / 4 sec = 10,000 joules*

8. Explain which single innovation in race car engineering you feel has been the most important.

*There are numerous possibilities, including safety devices, such as the HANS device, seat belts and roll bars; and engineering improvements, including aerodynamics and stronger engines.*